Nom_____

FITXA 3

data_____

IV

Escala de Sib M

Escala de SolM mixta principal

Mim natural

Mim Harmònica

Anàlisis i inversio rigurosa

Escriure la tònica que correspongui

En mode Menor

III

VII

En mode Major

VI

III

Tonalitats de

ReM

Mi m

Re m

Si M

La M

Sib M

Mib m

Reb M

Si m

Sol m

Lab M

Sol# m

Dir la tonalitat i la modalitat de les següents escales